Hello Parents & Guardians!

This school year has come to an end and summer has arrived! While summer is a time of fun, family and vacations, it is also important that your child reviews Math skills learned in Kindergarten, so they are all ready for first grade! Attached you will find your child's Math Summer packet. Please work with your child to complete all the pages of the packet over the summer. Your child will need to hand in this completed packet on the first day of school!

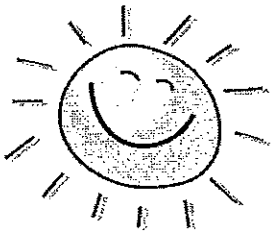

Have a fun, happy, and safe summer! I will see you all in September ☺

Mrs. Schiller

Name _____

Count & Compare
Sea Creatures

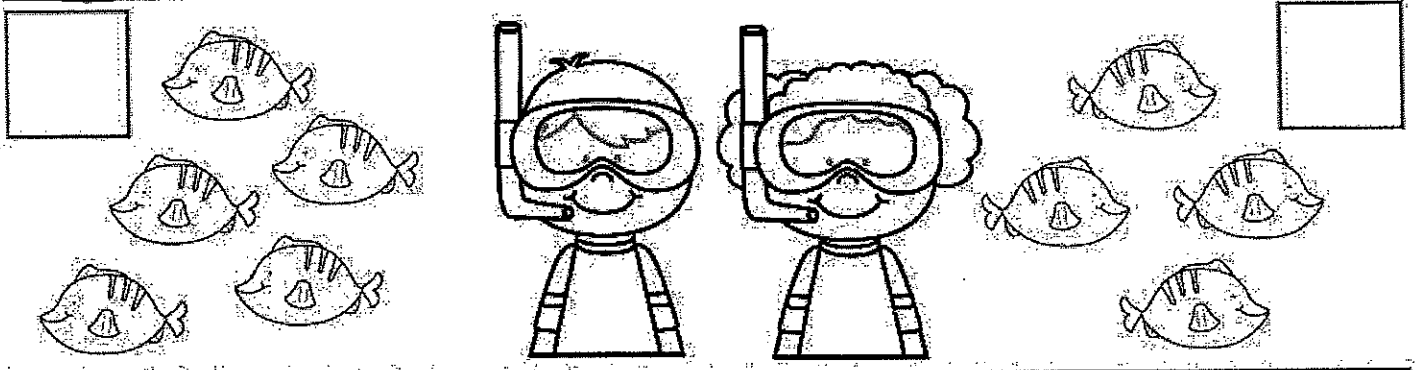

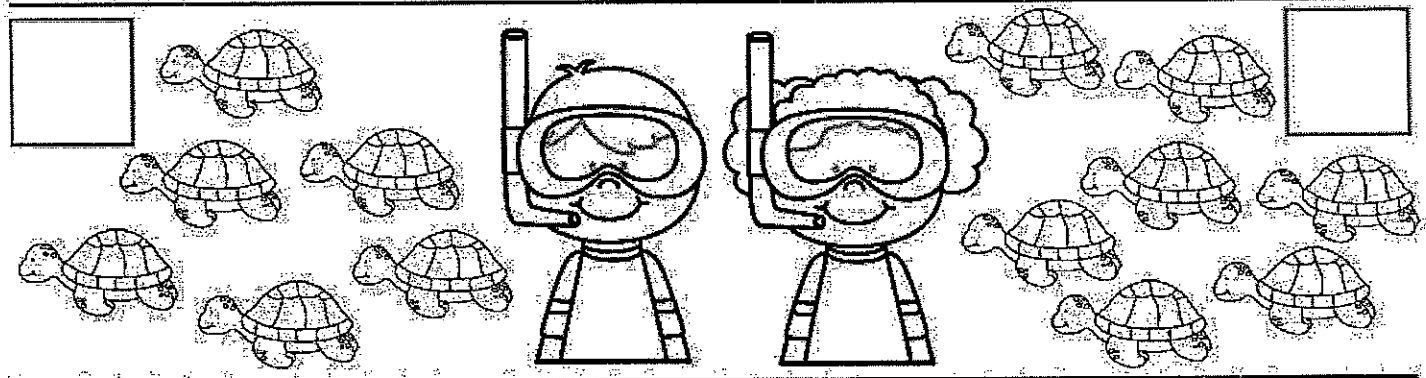

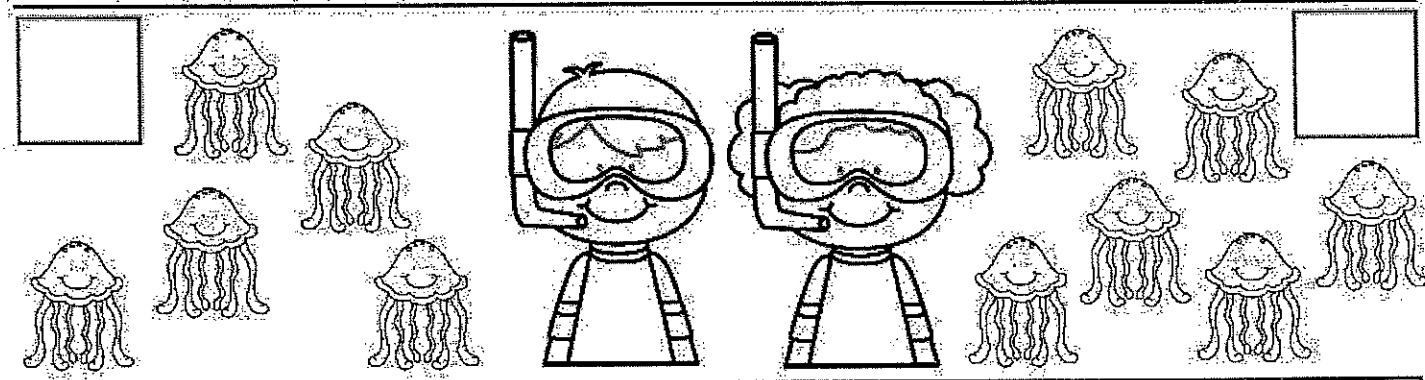

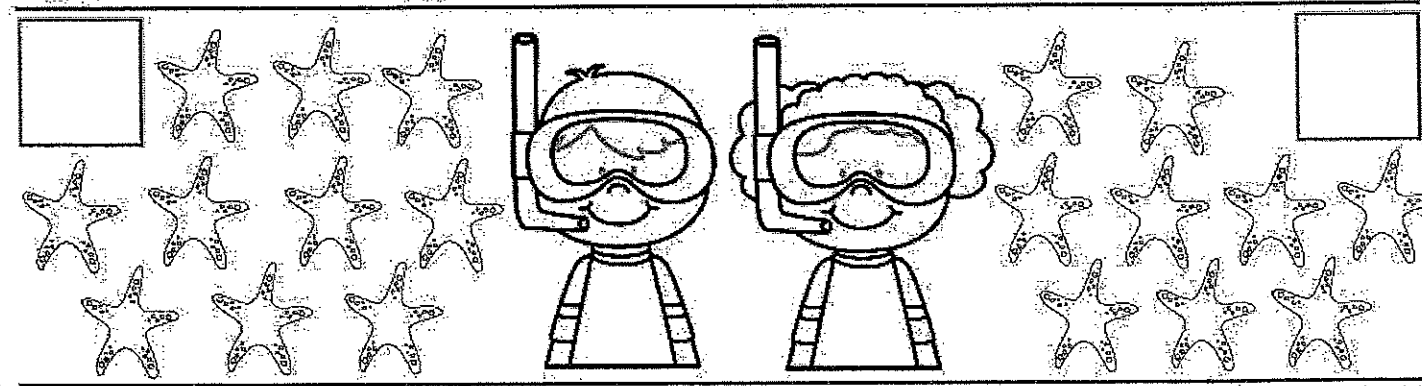

Directions: Who can see the most sea creatures? Count and write how many each child sees. Then color the child who sees the most sea creatures.

A Planning Playtime product. ©2016 by Amy Nielson. All rights reserved.

Whales Count by 10s

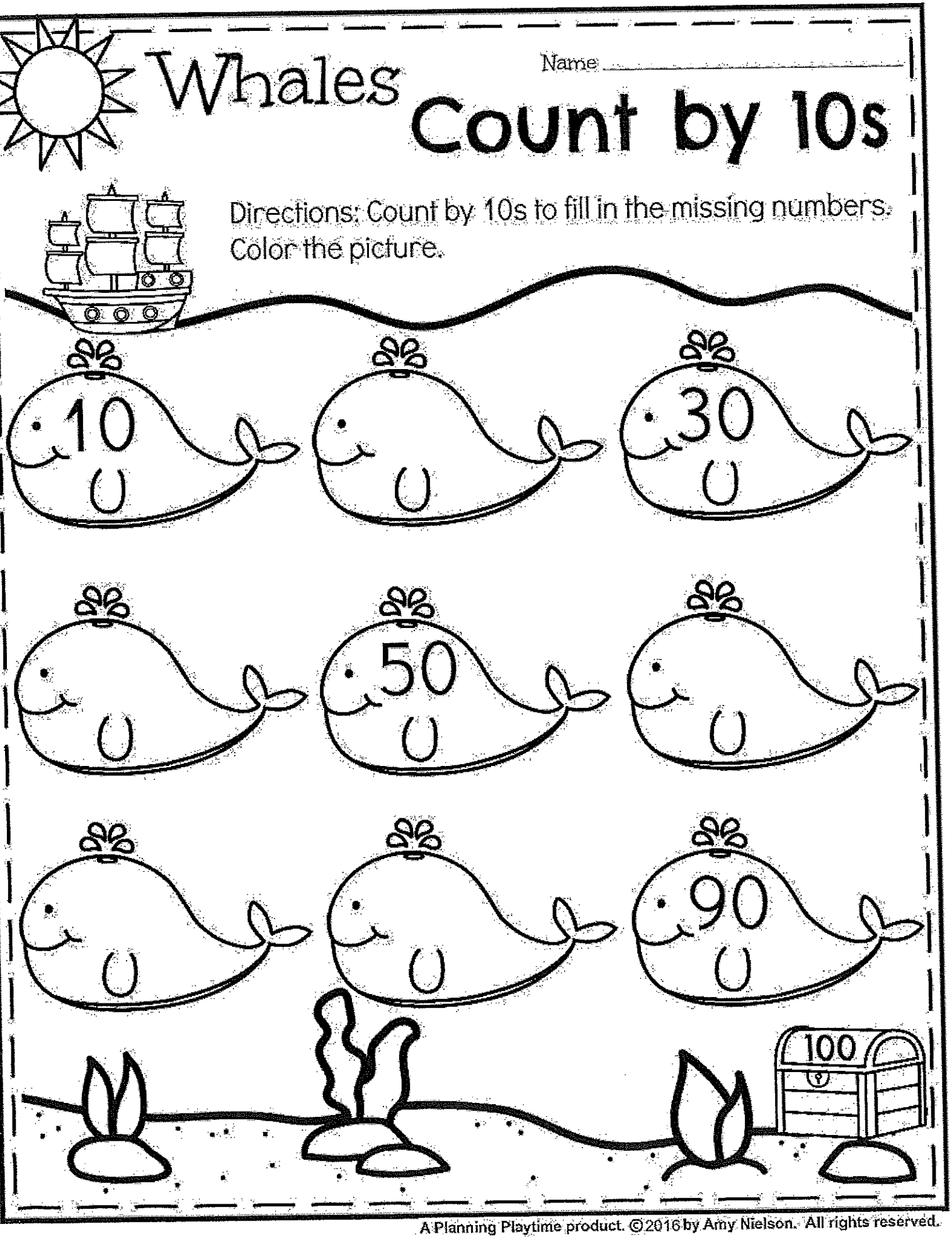

Name _____

Directions: Count by 10s to fill in the missing numbers. Color the picture.

A Planning Playtime product. ©2016 by Amy Nielson. All rights reserved.

Under the Sea Addition

Name _____

Directions: Count the creatures under the sea. Add them together. Then color the pictures.

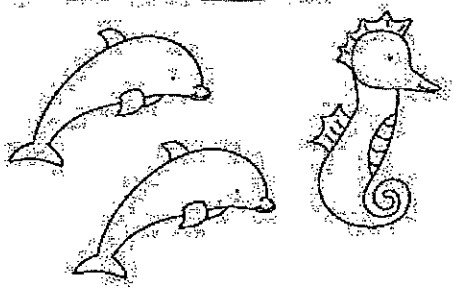

+ _____ = _____

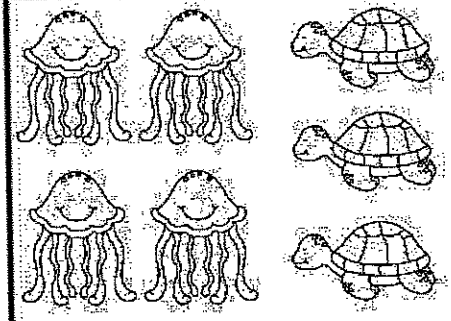

+ _____ = _____

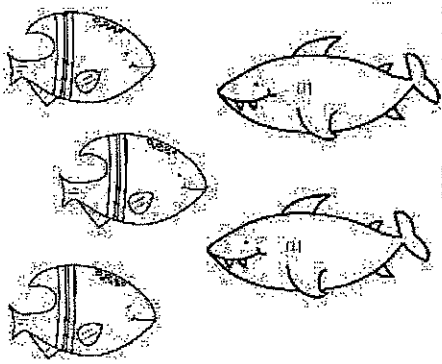

+ _____ = _____

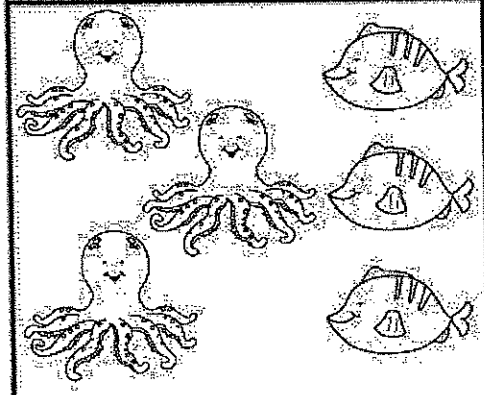

+ _____ = _____

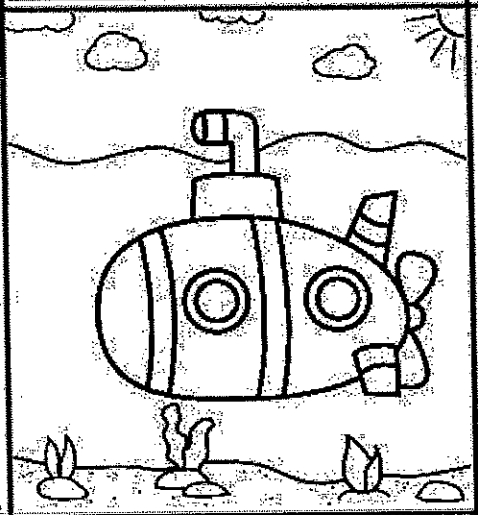

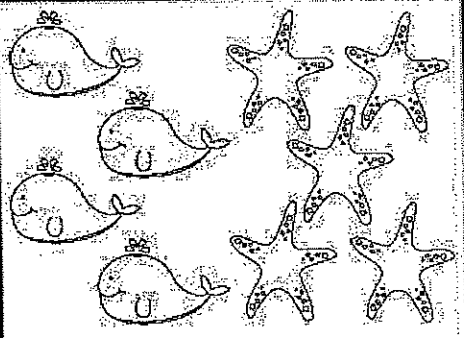

+ _____ = _____

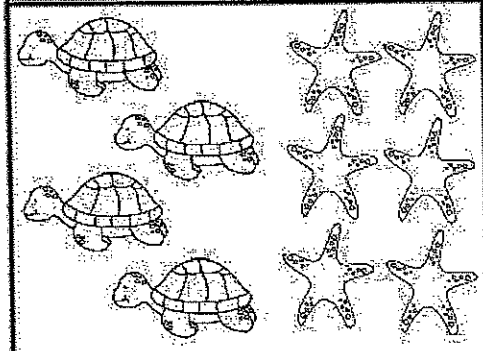

+ _____ = _____

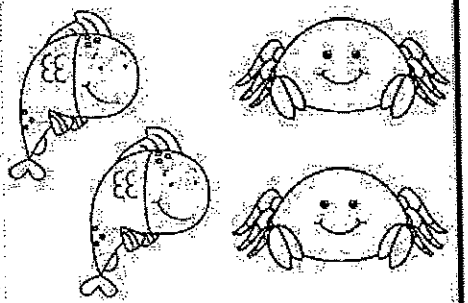

+ _____ = _____

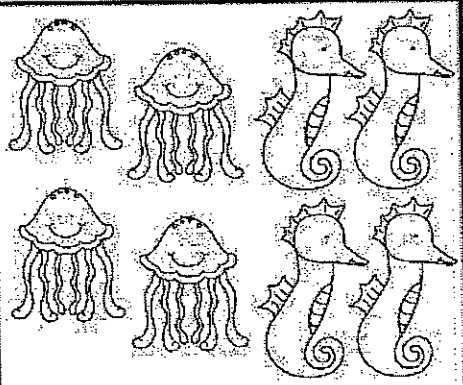

+ _____ = _____

A Planning Playtime product. ©2016 by Amy Nielson. All rights reserved.

Name _____

Count From Here
Popcicles

Directions: Complete the counting sequences. Then color the popcicles.

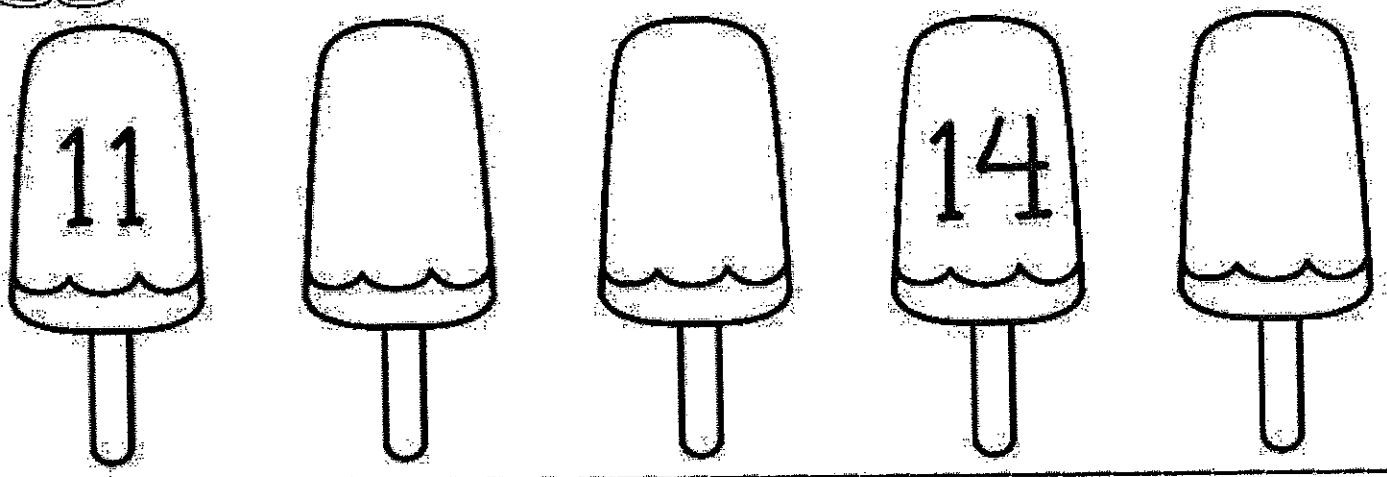

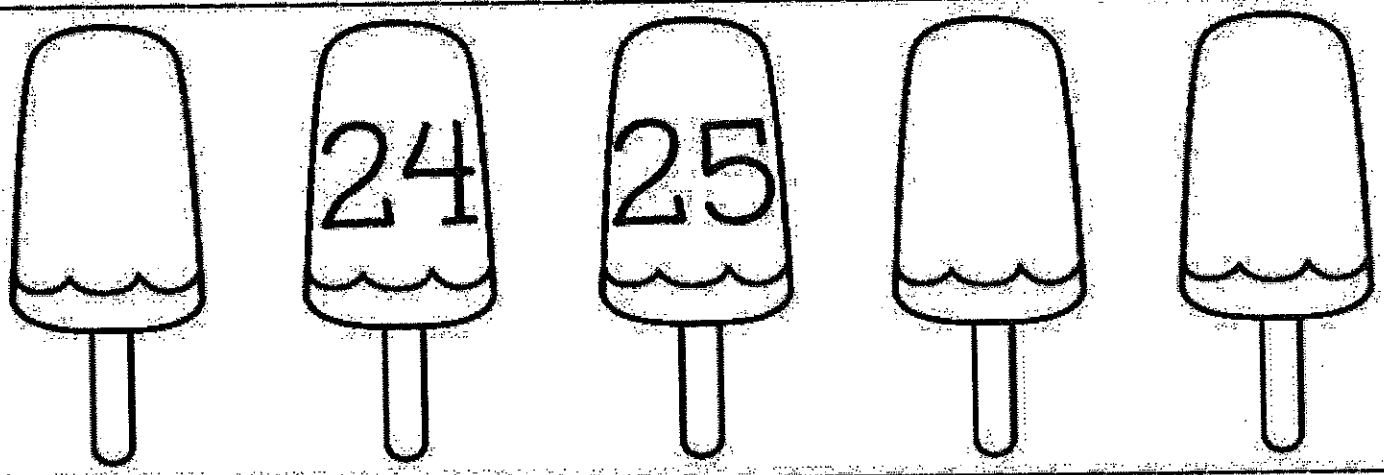

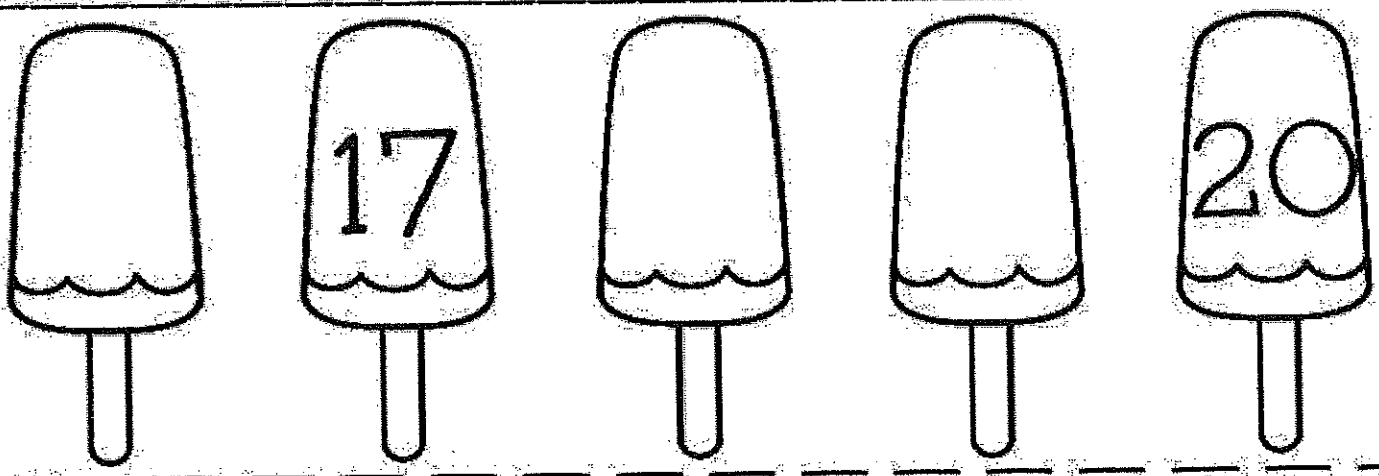

A Planning Playtime product. ©2016 by Amy Nielson. All rights reserved.

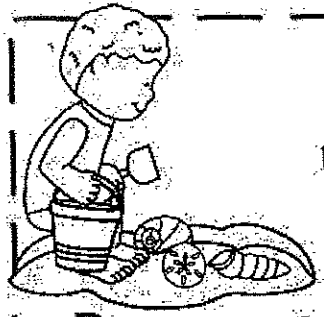

Name _____

How Many Shells

Ben gets 7 shells. He gives 3 of them to Meg. How many shells does Ben have left?

Draw a picture.

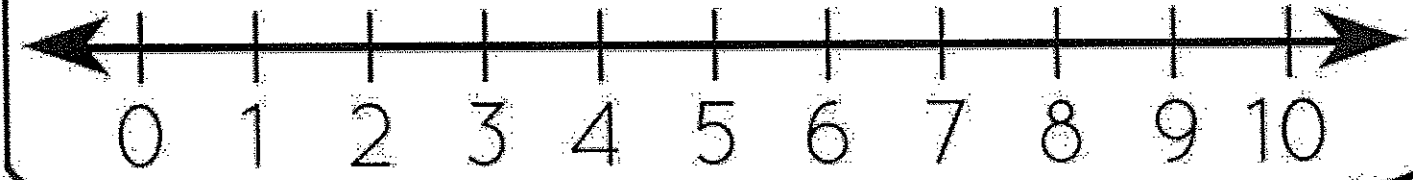

Use a number line.

Write the equation.

_____ - _____ = _____

Write the answer (difference).

_____ Shells

A Planning Playtime product. ©2016 by Amy Nielson. All rights reserved.

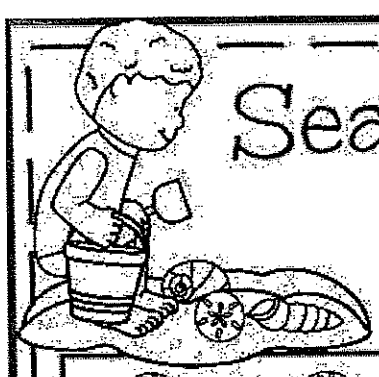

Sea Creatures Subtraction

Name _____

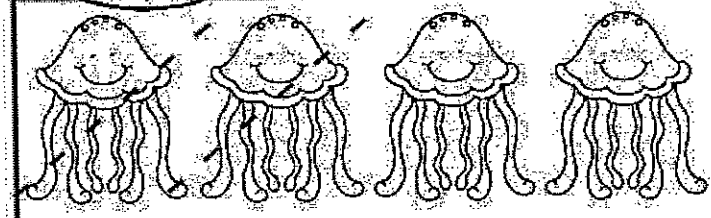

Directions: Use the pictures to solve the problems. Then color the pictures.

4 - 2 = _____

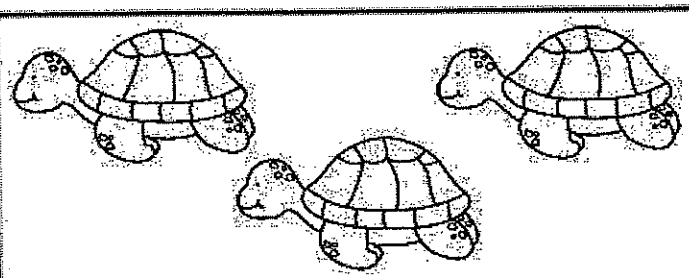

3 - 1 = _____

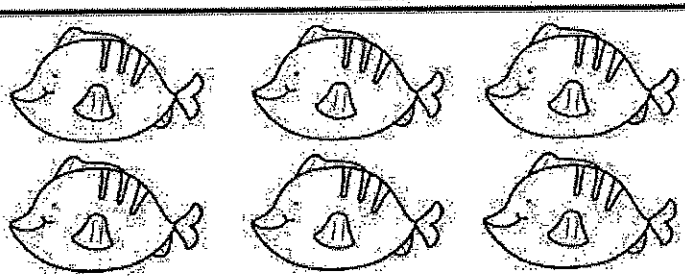

6 - 4 = _____

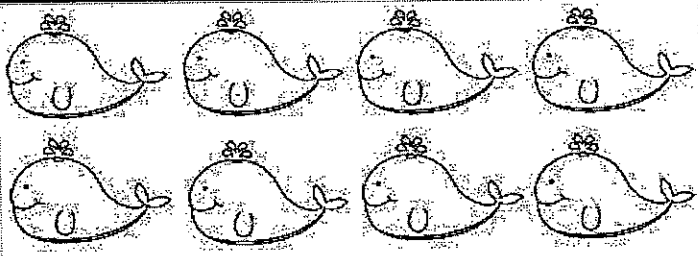

8 - 5 = _____

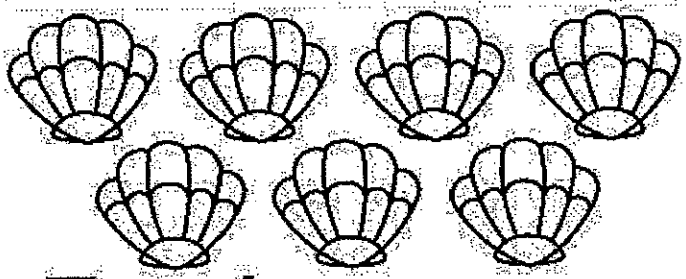

7 - 4 = _____

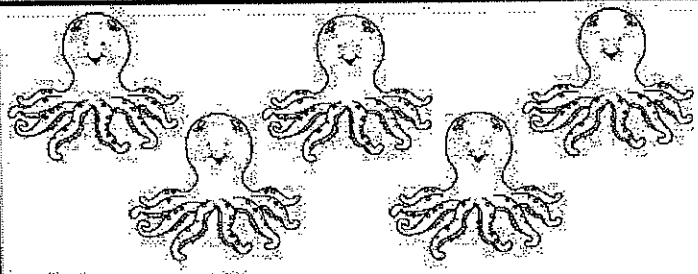

5 - 3 = _____

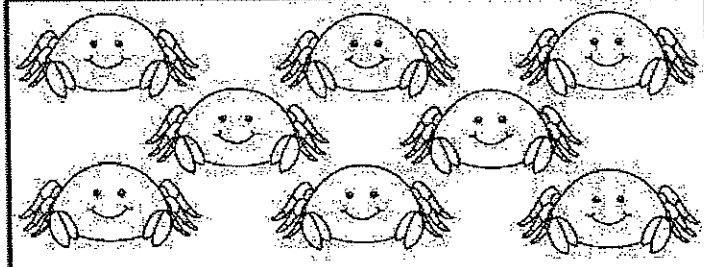

8 - 4 = _____

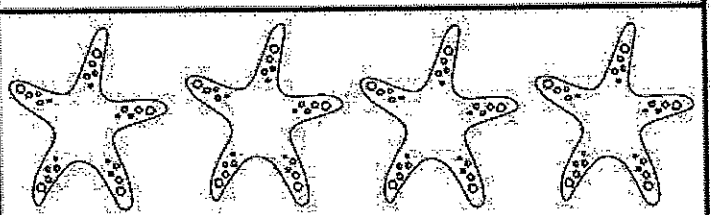

4 - 1 = _____

A Planning Playtime product. © 2015 by Amy Nielson. All rights reserved.

Find & Count Sea Creatures

Name _____

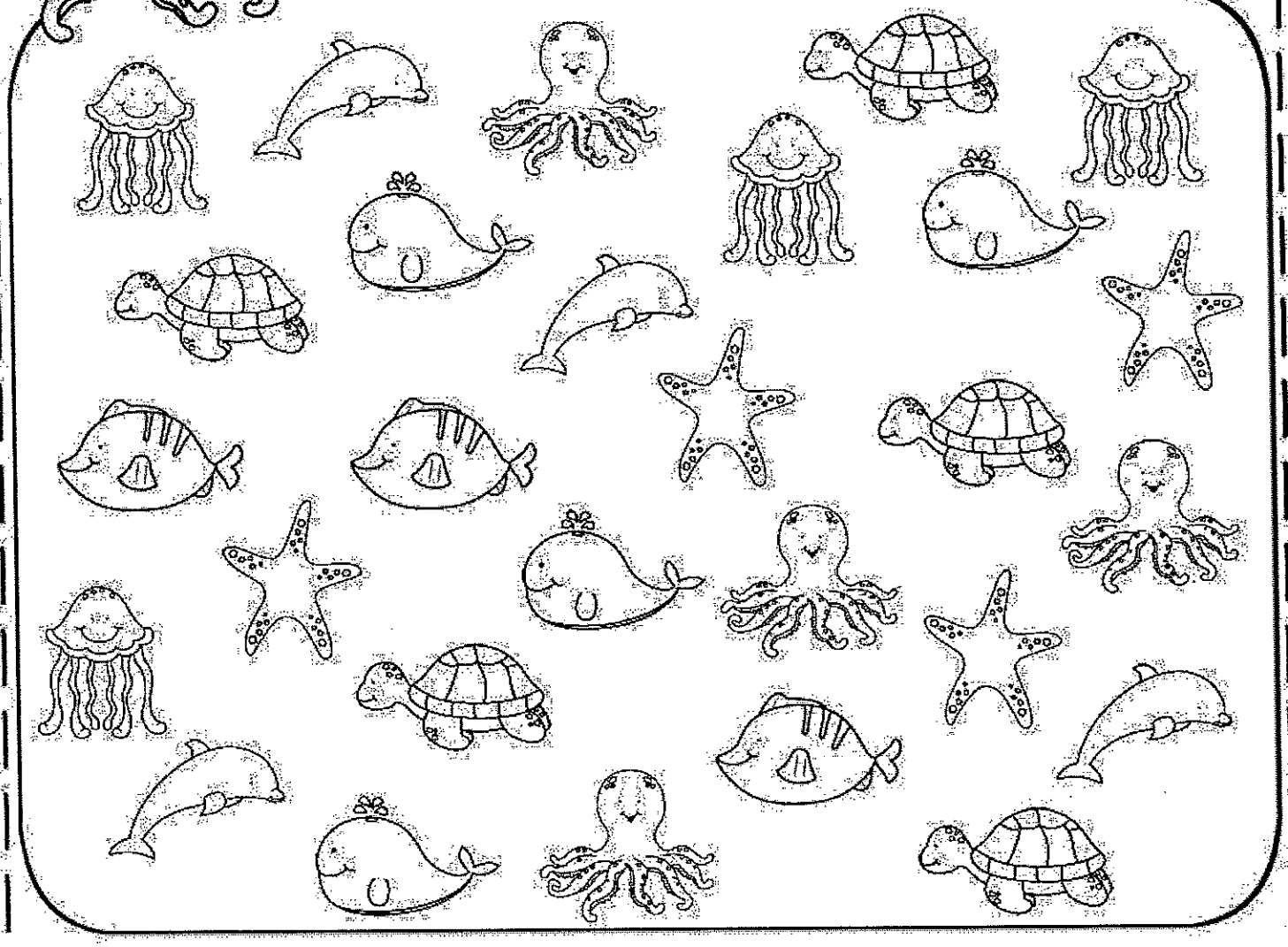

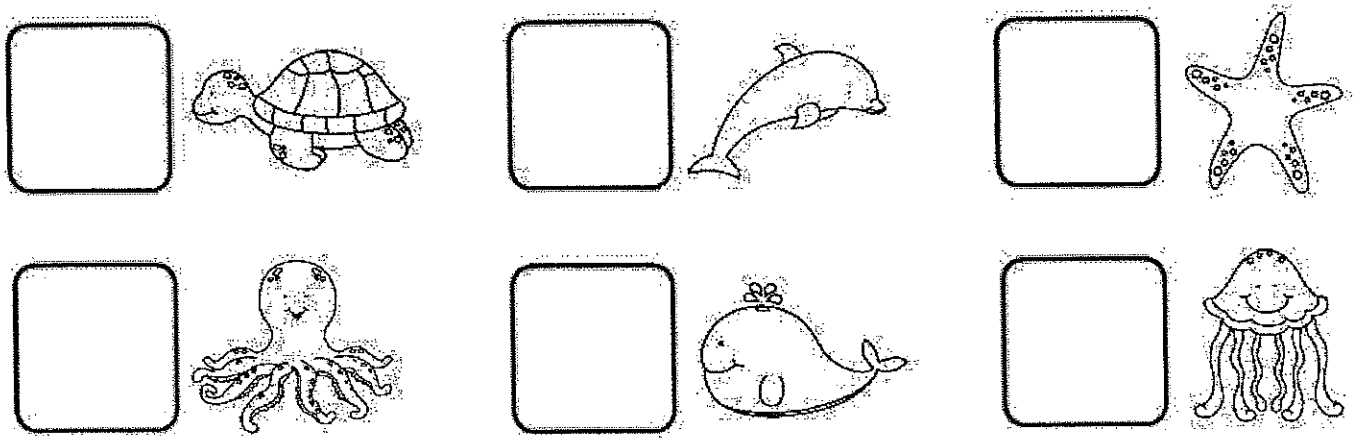

Directions: Choose a color for each sea creature. Find and color each one. Then count and write how many you found. Circle the one you found the most of.

A Planning Playtime product. ©2016 by Amy Nielson. All rights reserved.

Making 10

Name _____

Sea Creatures

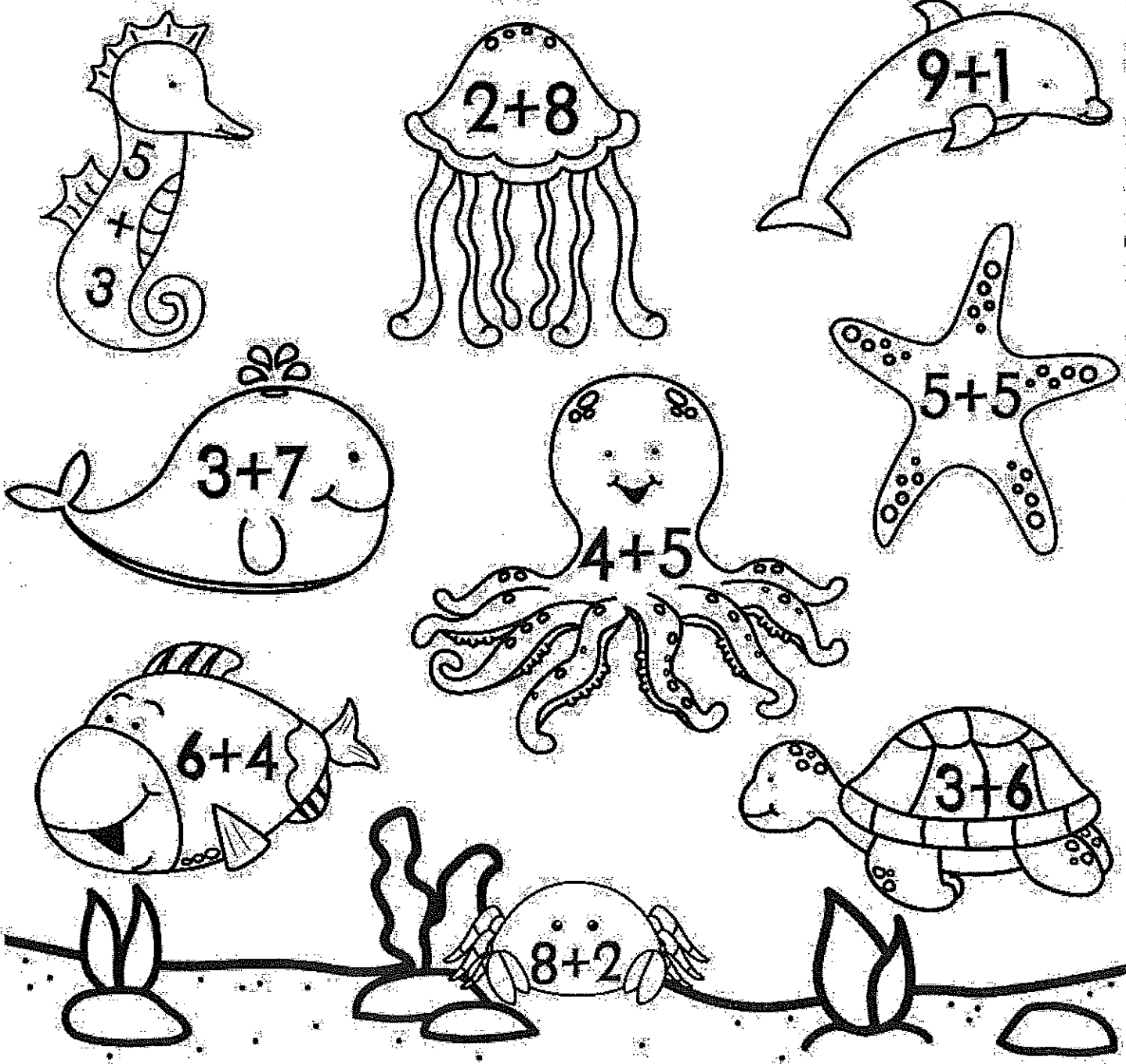

Directions: Color the sea creatures whose numbers together make 10.

A Planning Playtime product. ©2016 by Amy Nielson. All rights reserved.